Warm Up 10/27/22

Determine if the triangles are congruent. If they are, tell why and give a congruence statement.

1.

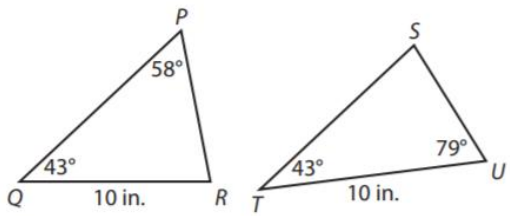

2.

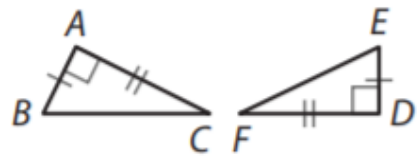

3.

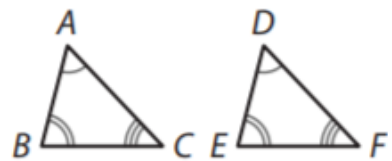

4.

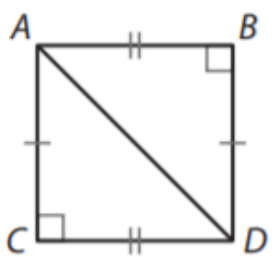

5.

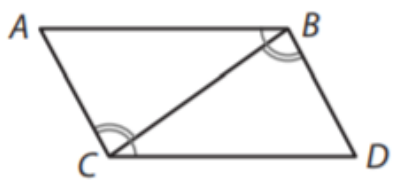

6.

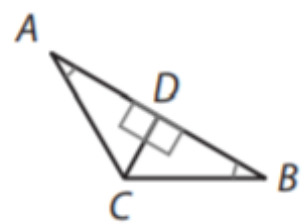