1. Find the midpoint of the line segment connecting the pair of points (3, -10) and (3, 6).

2. Points A, B, and C are collinear. Point B is between A and C. AB = x +1 BC = 3x AC =19

Find the value of x.

3. What is the distance between the points (8, -2) and (8, -5)?

4. Find the midpoint of the line segment connecting the pair of points (10, 2) and (8, 6).

5.

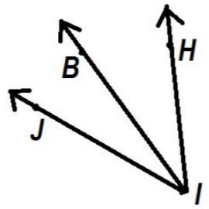

Find m JIH ∠ if m JIB ∠ = ° 65 and m BIH ∠ = ° 60 .

6.

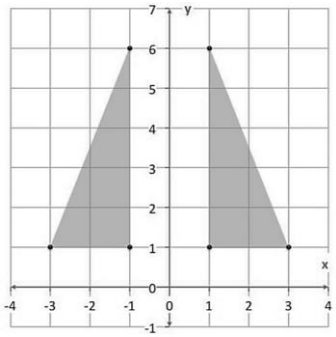

The triangles shown are the result of a reflection. What is the equation of the line of reflection?

7. What is the distance between the points (7, 4) and (-3, 6)?

8. Points A, B, and C are collinear. Point B is between A and C. AB = 3x+7 AC = 34 BC = x + 7

Find the value of x.

9.Triangle ABC is translated along vector < 7, -3 > to create the image A'B'C'. What are the coordinates of the vertex A'? A (6, 4) B (2, 1) C (2, 4)

10 .

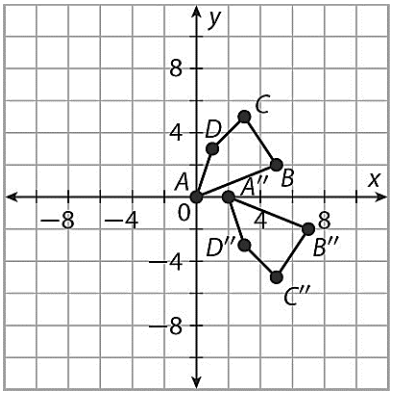

Describe one of the two rules that maps the preimage to its image in the picture below.

11.

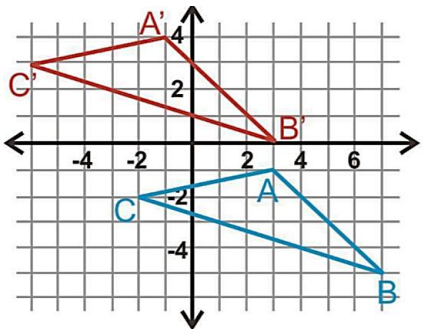

Describe the translation which maps the preimage into the image in the picture below.

12.

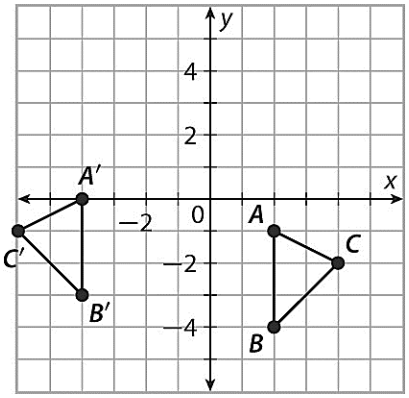

Describe the rule that maps the preimage to its image in the picture below.

13.

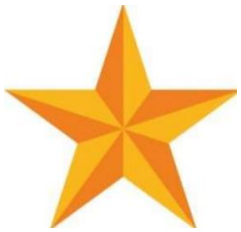

If the figure has rotational symmetry, what is the smallest positive angle of rotation?

14. How many degrees are in a 11-sided polygon?

15.

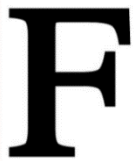

How many lines of symmetry does the object have?

16. How many sides are on a polygon with an angle sum of 5040°?

17.

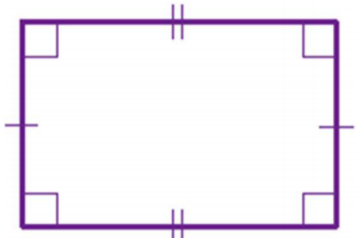

How many lines of symmetry does the object have?

18.

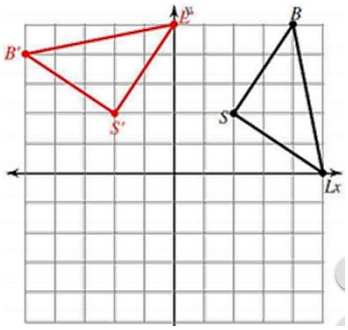

Describe the transformation.

19. Given Δ CBA $\cong$ Δ HKI , find the value of x if

CA = 2x + 19 and HI = 3x - 11

20.

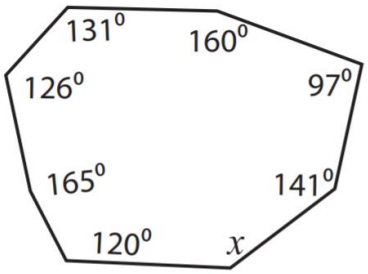

Find x.

21.

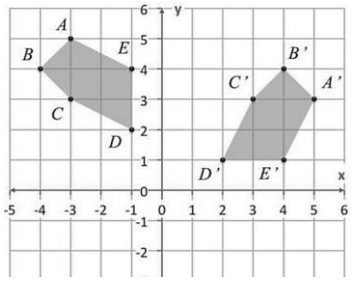

Describe the transformation.

22.

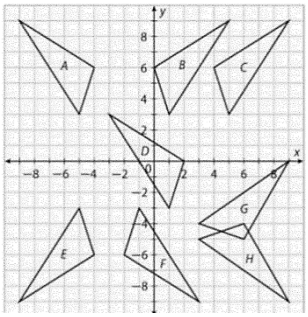

Which figure is the reflection of figure E over the x-axis?

23. Given Δ XYZ $\cong \Delta$ JKL . Find the values of x

if $m\angle Y = (3x+19)^\circ$ and $m\angle K = (7x+3)^\circ$.

24. The measure of angle A is 85°. Which angle has the smallest measurement?

A) an angle congruent to angle A
B) the complement of the angle A
C) the angle A
D) the supplement of the angle A

25. Given that two angles are a linear pair, they must also be supplements.

A) True B) False

26. Two angles are complements. The smaller angle is half the size of the larger angle. What is the measure of the larger angle?

27. Two vertical angles are _____ congruent?

A) Always B) Sometimes C) Never

28. Two angles are complementary. One of the angles is 9 times larger than the other. What is the measure of the smaller angle?

29.

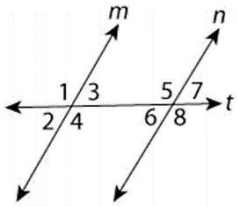

Angle 1 and angle 8 are what type of angle pair?

30.

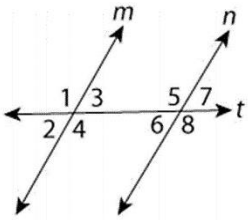

Angle 7 and angle 6 are what type of angle pair?

31.

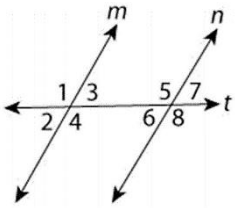

Angle 4 and angle 6 are what type of angle pair?

32.

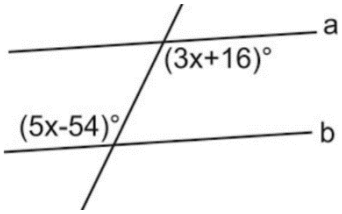

Find the value of x if $a \| b$.

33.

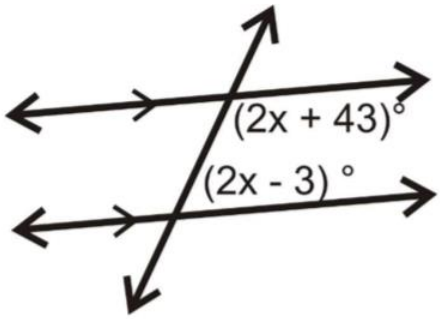

Find the value of x.

34.

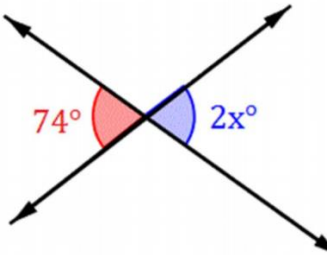

Find the value of x.

35.

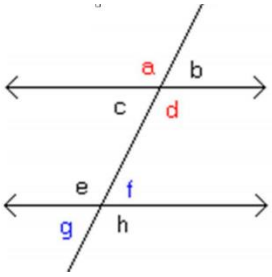

Angle b and what other angle are alternate exterior angles?

36. Through a point P not on line t, there is exactly 1 line _____ to line t.

A) adjacent B) equidistant

C) perpendicular D) None of these

37. If a figure in quadrant II is rotated 1890°, in which quadrant does it end up?

38. Two planes intersect at a _____.

A) point B) line

C) plane D) None of these

39. A right triangle has a leg with a length of 6 inches and hypotenuse with a length of 8 inches. What is the length of the other leg?

40. A right triangle has legs with a length of 7 inches. What is the length of the hypotenuse?

41. Which of the sets of numbers below does not form a Pythagorean triple?

A) 6, 8, 10 B) 3, 4, 5

C) 3, 3, 3 D) 5, 12, 13

42. Find the equation of a line in slope intercept form which is perpendicular to the line $y = -2x + 1$

and contains the point (2, 3).

43–Find the equation of a line in slope intercept form which is parallel to the line $y = -3x - 1$ and contains the point (2, 7).

44. Find the equation of a line in slope intercept form which is parallel to the line y = 0 and contains the point (6, 3).

45. Find the equation of a line in slope intercept form which is perpendicular to the line $y = 2x$ and contains the point (4, 1).

46.

Statements	Reasons
5 (x + 4) = 60	Given
5x + 20 = 60	Distributive Property
5x = 40	(1)
x = 8	(2)

Select the best pair of Reasons to fill in the blanks.

A) (1) Subtraction property of equality (2) Division Property of Equality
B) (1) Distributive Property (2) Multiplication Property of Equality
C) (1) Subtraction Property of Equality (2) Symmetric Property of Equality
D) None of the above

47.

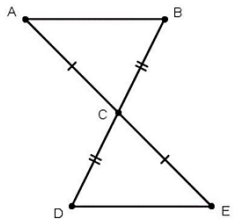

Which theorem or postulate would be used to prove triangle congruence for the triangles shown below? B

A) SSS B) SAS

C) ASA D) AAS

48.

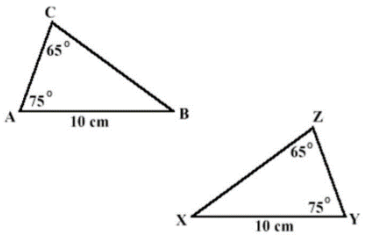

Which theorem or postulate would be used to prove triangle congruence for the triangles shown below?

A) SSS B) SAS

C) ASA D) AAS

49.

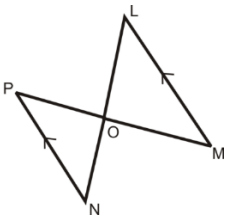

In order to use the ASA Congruence Theorem, which additional piece of information would be needed?

50.

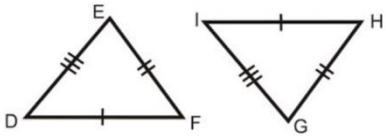

Which theorem or postulate would be used to prove triangle congruence for the triangles shown below?

A) SSS B) SAS

C) ASA D) AAS

51.

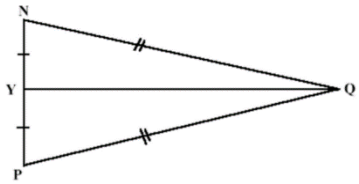

True or False - The Hypotenuse-Leg Congruence Theorem could be used to prove that these are congruent triangles.

A) True B) False

52.

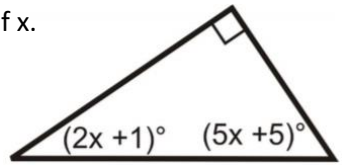

Find the value of x.

53.

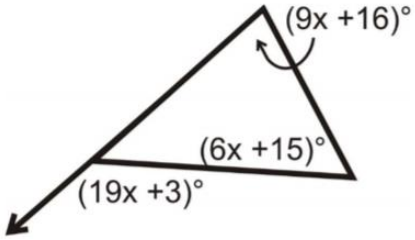

Find the measure of the exterior angle.

54.

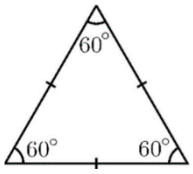

Name the triangle

A) Equilateral B) Equiangular

C) Regular D) All of the above

55.

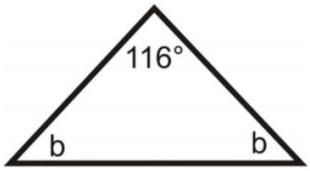

Solve for b:

56.

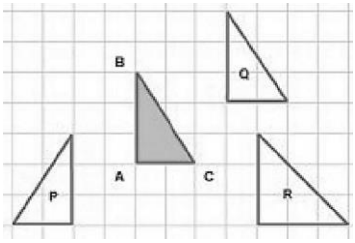

Describe the translation which maps the preimage ΔABC into the image Q in the picture below.

A) $(x, y) \rightarrow (x+3, y-2)$

B) $(x, y) \rightarrow (x-2, y-2)$

C) $(x, y) \rightarrow (x+3, y+2)$

D) $(x, y) \rightarrow (x+5, y-2)$

57.

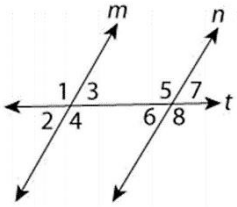

Angle 2 and angle 4 are what type of angle pair?

58.

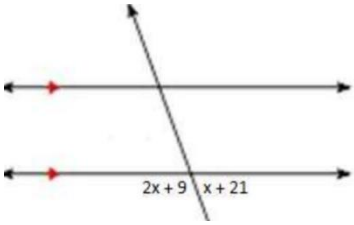

Find the value of x.

59. Line a contains the points (-3, 2) and (-1, 6).

Line b contains the points (-3, 7) and (-2, -5).

What do you know about line a and b?

60.

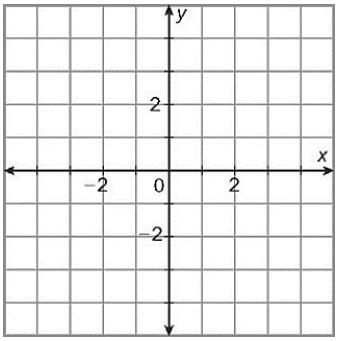

What is the most precise name of the shape with the given vertices?

A(-3, 2), B(1, 3), C(3, 1), D(2, -3)

61.

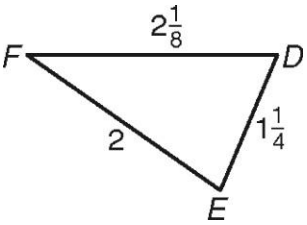

Arrange the angle measures of the triangle from least to greatest.

62. A triangle has side lengths 7 and 15. What are the possible side lengths for the third side?

63.

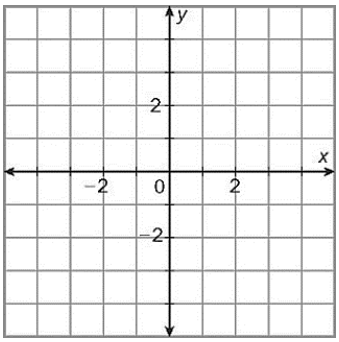

What is the most precise name of the shape with the given vertices?

A(-1, 3), B(2, 0), C(-2, -4), D(-5, -1)

64.

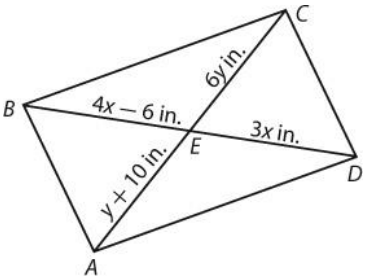

$ABCD$ is a parallelogram. Find BD and AC.

65.

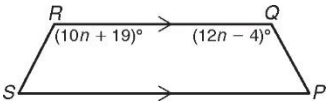

Find the value of n so that trapezoid $PQRS$ is isosceles.